This file was downloaded from the American Curriculum website

American curriculum almanahj.com/us

10000 to up Numbers and subtraction and Addition about Worksheet الملف

Almanahj Website → American curriculum → 1st Grade → Math → Term 1 → The file

More files for 1st Grade , Subject Math , Term 1

Worksheet about Rounding off and Ordering and Comparing Numbers and Ordinal Numbers	1
End of math Unit Test	2
Worksheet about numbers Ones and tens	3
Important math exam	4
Worksheet about less and greater number	5
Worksheet about even and odd number	6
Worksheet about Plural	7

HWOO – Weeks 3 & 4:
Math Assessment

1. Addition without regrouping. Add:

A) 5,362 + 506 = _____

B) 6,542 + 3,050 = _____

DOWNLOAD MORE FROM alManahj.com/us

2. Addition with regrouping. Add:

1.
```
    7 3 8
+   6 9 5
-------
```

2.
```
    8 6 7
+   3 6 7
-------
```

3.
```
    6 7 9
+   8 4 6
-------
```

4.
```
    5 6 7
+   9 4 8
-------
```

3. Fill in the blanks:

1.

Step 1

$$\begin{array}{r} 5,5\overset{1}{3}2 \\ +\ 2,989 \\ \hline \square \end{array}$$

Add the ones and regroup the ones.

2 ones + 9 ones

= _____ ones

= _____ ten _____ one

Step 2

$$\begin{array}{r} 5,\overset{1}{5}\overset{1}{3}2 \\ +\ 2,989 \\ \hline \square \end{array}$$

Add the tens and regroup the tens.

1 ten + 3 tens + 8 tens

= _____ tens

= _____ hundred _____ tens

Step 3

$$\begin{array}{r} \overset{1}{5},\overset{1}{5}\overset{1}{3}2 \\ +\ 2,989 \\ \hline \square \end{array}$$

Add the hundreds and regroup the hundreds.

1 hundred + 5 hundreds + 9 hundreds

= _____ hundreds

= _____ thousand _____ hundreds

DOWNLOAD MORE
alMaahj.com/us

4. Solve this word problem:

The Boy Scouts collected 2,486 gifts for a children's home.
The Girl Scouts collected 3,787 gifts for a senior center.
How many gifts did they collect in all?

Answer: _____

5. Solve this word problem:

A baker baked 1,464 rolls on Saturday.
He baked 1,867 more rolls on Sunday than on Saturday.
How many rolls did he bake on Sunday?

Answer: _____

6. Subtraction <u>without</u> regrouping. Subtract:

$$\begin{array}{r} 3,987 \\ -\ 1,752 \\ \hline \end{array} \qquad \begin{array}{r} 5,385 \\ -\ 1,234 \\ \hline \end{array}$$

7. Subtraction <u>with</u> regrouping. Subtract:

$$\begin{array}{r} \square\ \square \\ \cancel{6},000 \\ -\ 3,700 \\ \hline \end{array}$$

6 thousands = ____ thousands ____ hundreds

____ hundreds − 7 hundreds = ____ hundreds

____ thousands − 3 thousands = ____ thousands

$$\begin{array}{r} \square\ \square \\ \cancel{2},000 \\ -\ 1,400 \\ \hline \end{array}$$

2 thousands = ____ thousands ____ hundreds

____ hundreds − 4 hundreds = ____ hundreds

____ thousand − 1 thousand = ____ thousands

DOWNLOAD MORE FROM alManahj.com/us

8. Fill in the blanks:

$$\begin{array}{r} \square\ \square \\ 3,\cancel{5}\cancel{4}8 \\ -\ 2,175 \\ \hline \end{array}$$

Step 1 8 ones − 5 ones = ____ ones

Step 2 5 hundreds 4 tens

= ____ hundreds ____ tens

Step 3 ____ tens − 7 tens = ____ tens

Step 4 ____ hundreds − 1 hundred

= ____ hundreds

Step 5 3 thousands − 2 thousands

= ____ thousand

9. Subtraction across zeros. Subtract:

$$\begin{array}{r} 7,\ 0\ 0\ 5 \\ -\ 3,\ 4\ 6\ 8 \\ \hline \end{array} \qquad \begin{array}{r} 8,\ 0\ 6\ 0 \\ -\ 2,\ 3\ 8\ 4 \\ \hline \end{array}$$

DOWNLOAD MORE FROM aIManahj.com/us

10. Solve this word problem:

A factory produces 8,000 loaves of bread and 6,800 buns a day. How many more loaves of bread than buns does the factory produce in a day?

Answer: _____