This file was downloaded from the American Curriculum website

American curriculum
almanahj.com/us

Standard Pentaksiran 2 Year Science about Worksheet الملف

Almanahj Website → American curriculum → 2nd Grade → Science → Term 1 → The file

More files for 2nd Grade , Subject Science , Term 1

Worksheet about Storing the Components	1
Worksheet about Disassemble and Store Model	2
Worksheet about Components and Illustrated Manual	3
Worksheet about Mixture	4
Worksheet about balanced diet	5
Worksheet about Health and body	6
Worksheet about science review	7

E) Observe the diagrams below, then complete the following sentence with the words given.

thinner	taller	smaller
shorter	bigger	fatter

1.

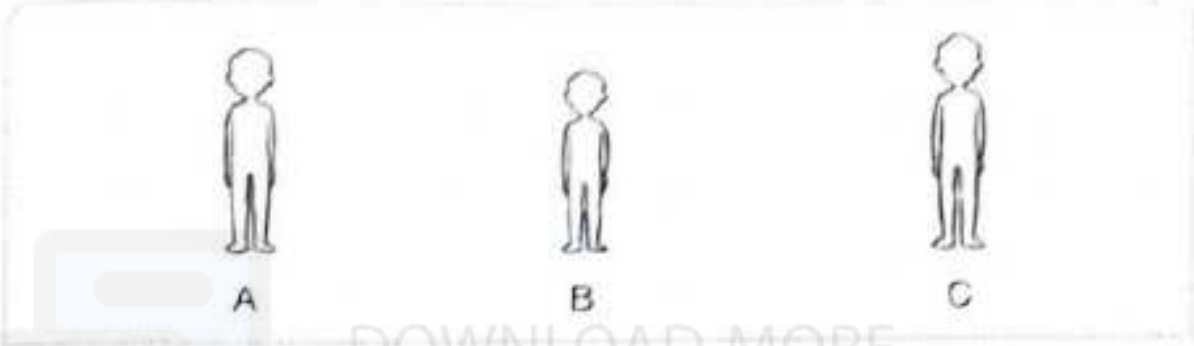

Height

The height of pupil A is _____ than pupil B but _____ than pupil C.

DOWNLOAD MORE FROM alManahj.com/us

2.

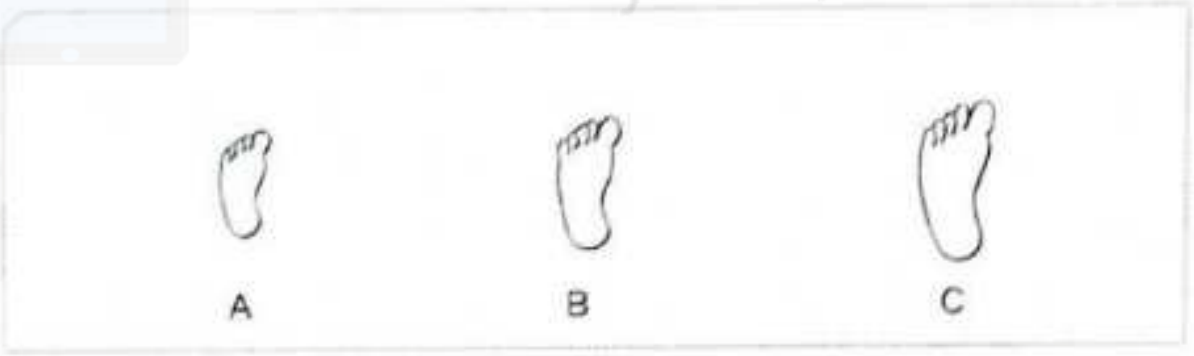

Foot size

The foot size of pupil B is _____ than pupil A but _____ than pupil C.

3.

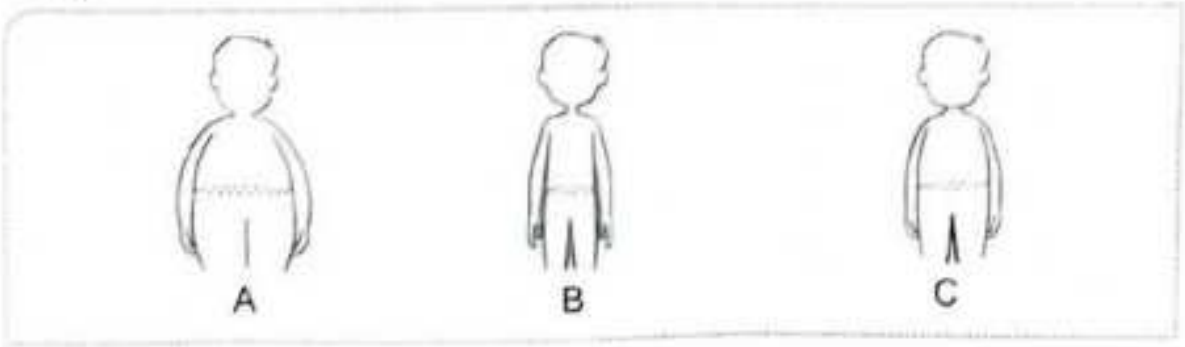

Weight

Pupil C is _____ than pupil B but _____ than pupil A.

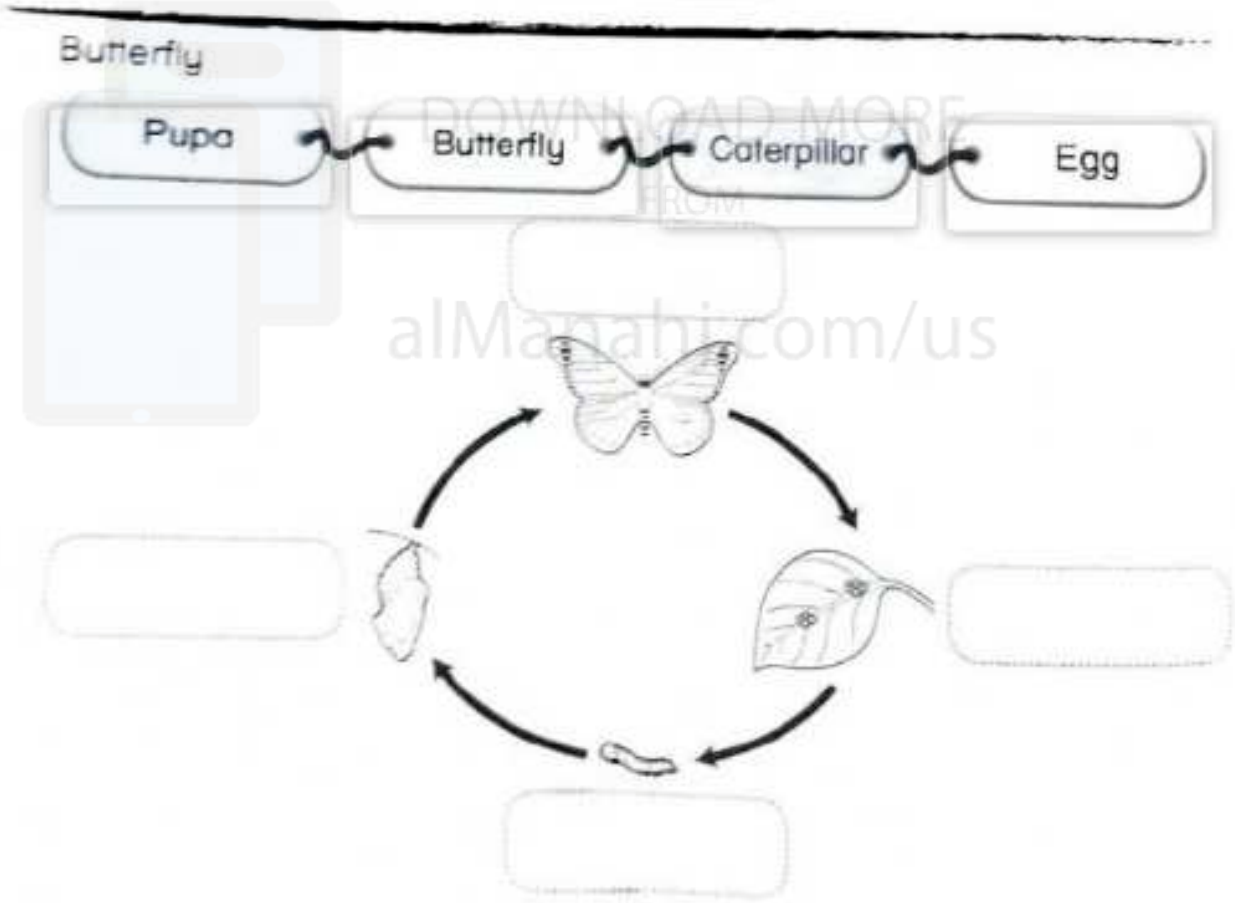

D) Complete the life cycle of a butterfly correctly.

DOWNLOAD MORE FROM alManahj.com/us

C) Choose the missing basic needs for seed germination.

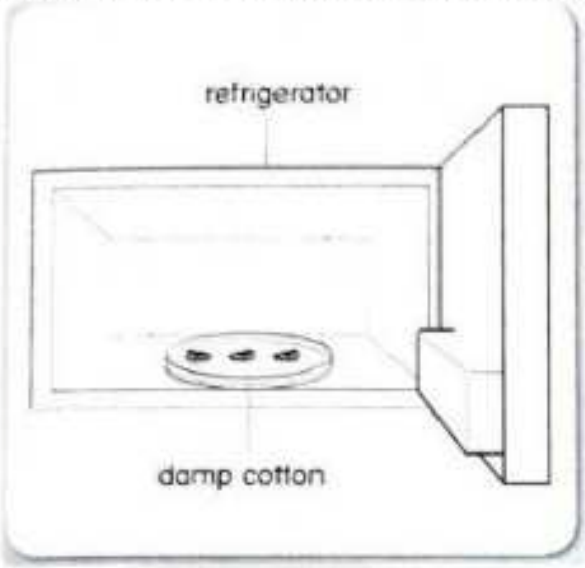

Water — A

Air — B

Suitable temperature — C

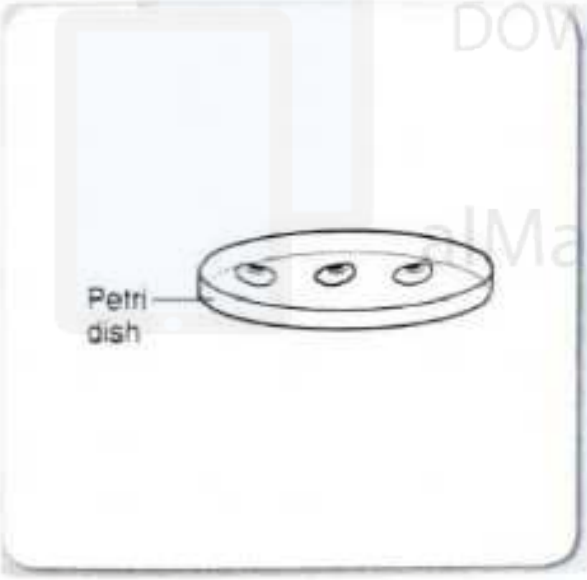

Water — A

Air — B

Suitable temperature — C

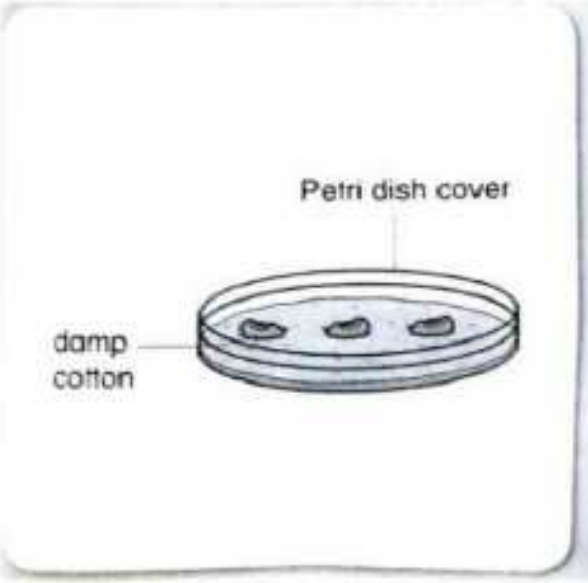

Water — A

Air — B

Suitable temperature — C

DOWNLOAD MORE
alManahj.com/us

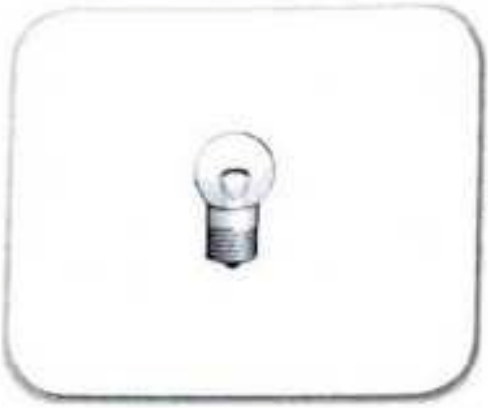

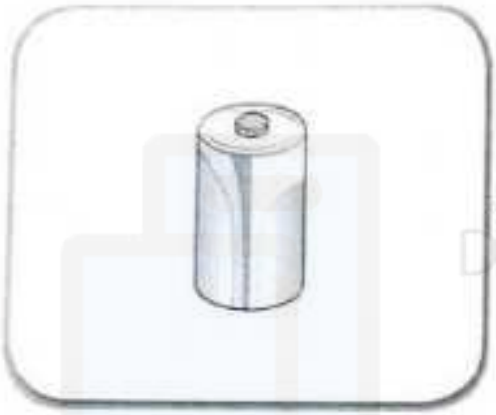

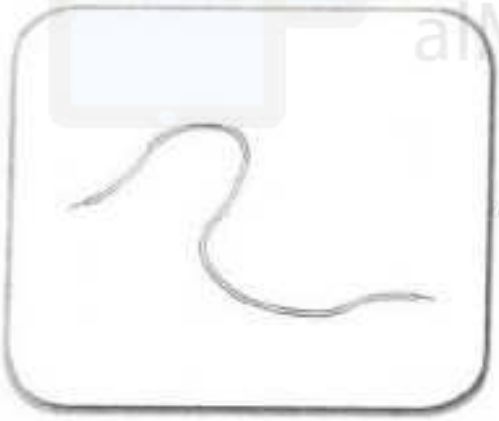

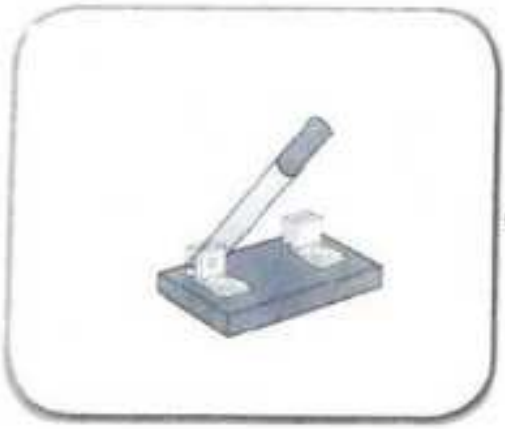

B) Match the following components with its function correctly.

- Supply the energy
- Flow electric current
- Connect or break electric current
- Produces light

DOWNLOAD MORE
FROM
alManahj.com/us

Section B

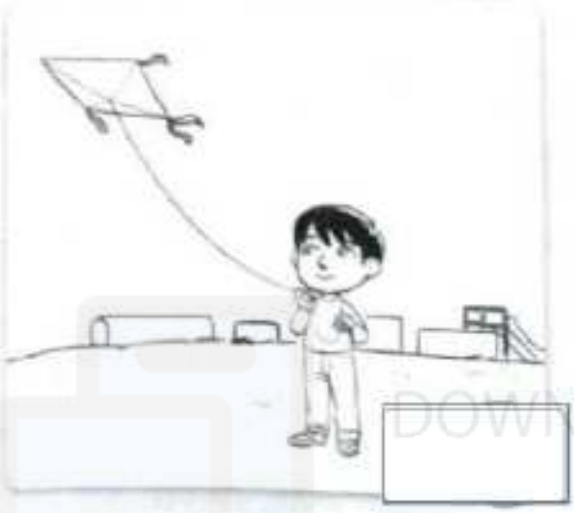

A) Write 'G' for a good effect and 'B' for harmful effect of moving air in human's life.

1.

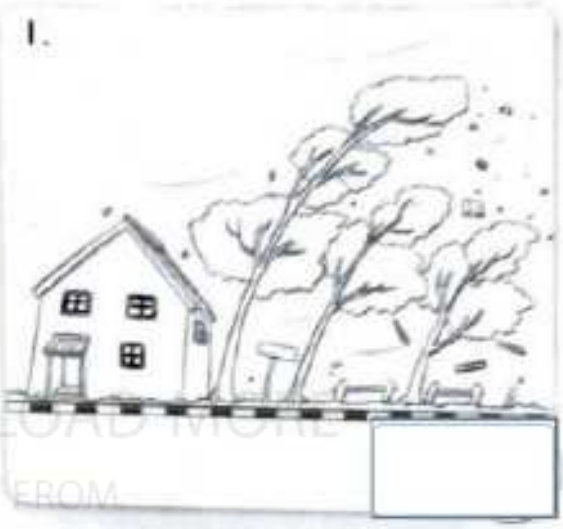

2.

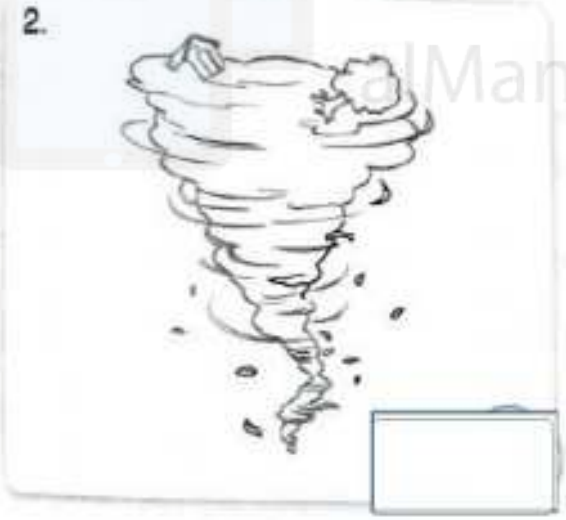

3.

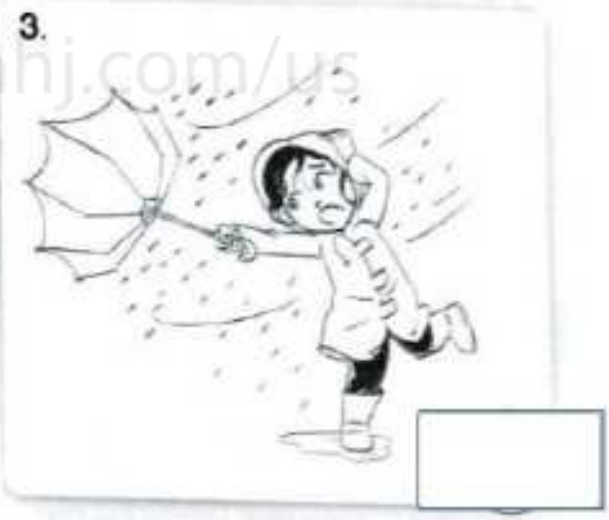

4.

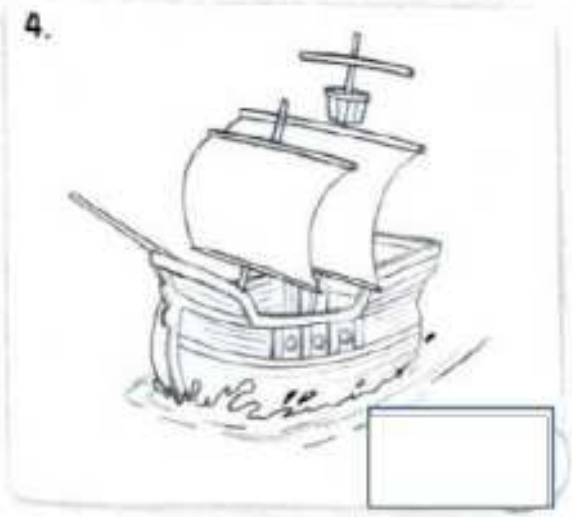

5.

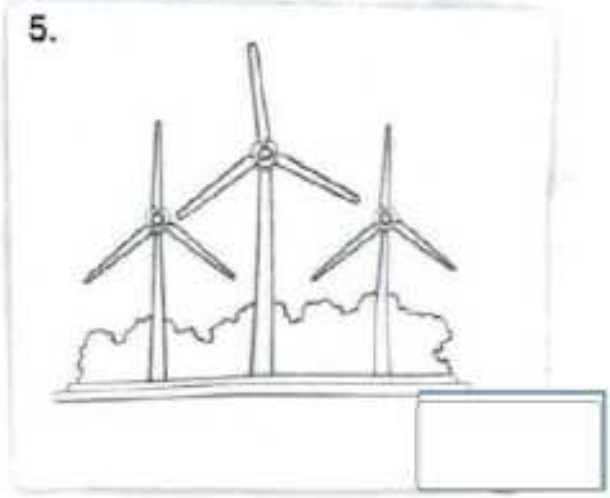

DOWNLOAD MORE FROM AlManahj.com/us

SK TABUAN HILIR

PENTAKSIRAN SETARA STANDARD (2021)

(AKHIR TAHUN)

YEAR 2

Name:_____ Class:_____

DOWNLOAD MORE
FROM
alManahj.com/us

SCIENCE DLP

YEAR 2

SECTION B (40 MARKS)

Question	Marks
A	12
B	8
C	6
D	8
E	6
Total	40