This file was downloaded from the American Curriculum website

Earth of Subsystem about Worksheet الملف

Almanahj Website → American curriculum → 11th Grade → Geology → Term 1 → The file

More files for 11th Grade , Subject Geology , Term 1

Guess What?

Directions: The picture in each item depicts a certain characteristic of Earth as a planet of life. Fill in the missing letters to form the words or phrases implied. Analyze each picture and given clue letters to answer this activity. Write your answers in a separate sheet of paper.

1.

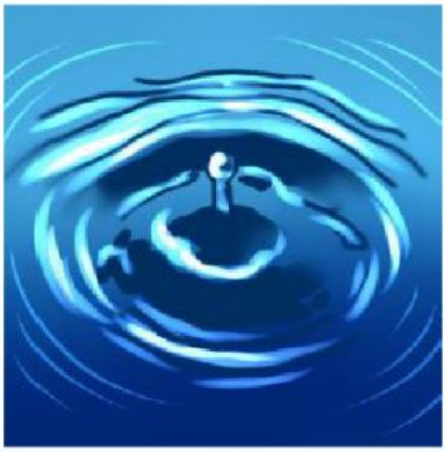

L __ __ U __ __ W __ T __ __

2.

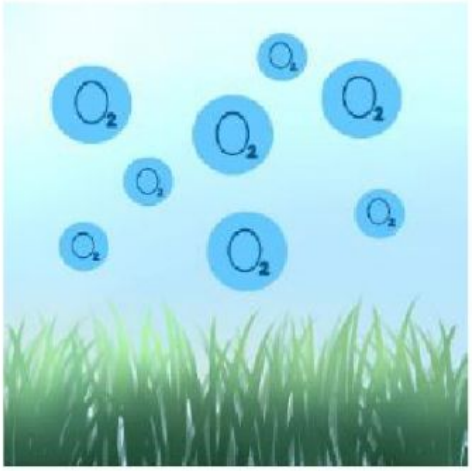

P__ __ S __ __ __ E of __ X__G __ N

3.

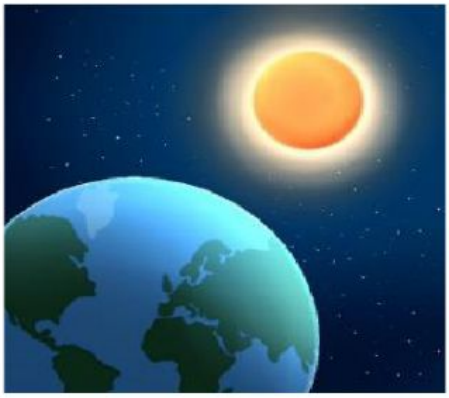

D __ S __ __N __ E of E __R T __ from the __ U N

4.

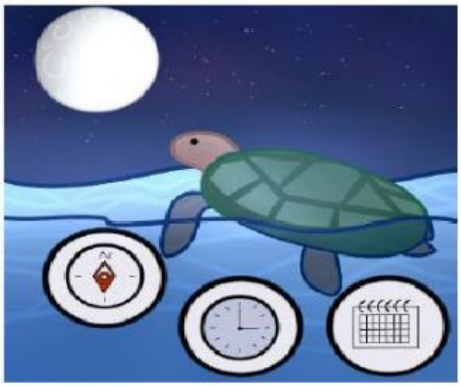

I __ F __ U __ N __ E of M __ O __ on E _RT __

5.

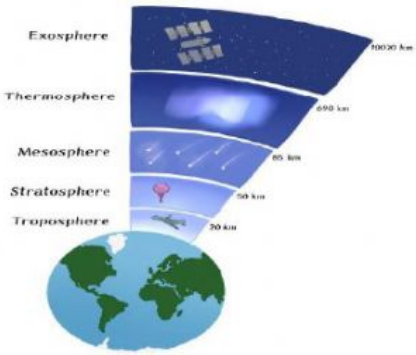

E __ R__ H'S A T __ O __ P H __ R __

IDENTIFICATION:
Directions: Put a check (/) mark for statements that describes the uniqueness of Earth. Write your answers in sheet of paper.

_____1. Presence of oxygen in the atmosphere has no effect on the Earth's life forms.

_____2. There is a continuous flow of energy within the Earth's system.

_____3. The energy of the sun drives all life processes on Earth.

_____4. Earth is positioned in the Goldilocks zone.

_____5. Earth's water in the form of ice and is readily available for organism.

III. Answer as Directed

Directions: Describe the earth as a planet of life based on the specifications written inside the left boxes. Write your descriptions on the right boxes.

Surface Features of Earth	
Atmospheric Features	
Relative Distance from the Sun	
Presence of Water	
Influence of its moon	
Other Factors	