This file was downloaded from the American Curriculum website

Science Earth to Intro about Worksheet الملف

Almanahj Website → American curriculum → 12th Grade → Geology → Term 1 → The file

More files for 12th Grade , Subject Geology , Term 1

Worksheet about History of Earth	1
Worksheet about Earth and Mars	2

Earth/Environmental Science
Laboratory Safety

Name _____
Period _____ Date _____

Preventing Accidents

- Accidents in the science lab, as in the home or work place, can be _____:
  - Stop to _____!
  - _____will help, if exercised
  - What will be the _____of what I do next?
  - If in doubt, ask the teacher.

Eye Protection

- Safety goggles should be worn when using _____or when _____objects or tools are being used.
- Safety goggles can be used by more than one person if _____between uses. Goggle sanitizers are used for this purpose.

Proper Attire

- Avoid _____garments; avoid things that _____
  - These get _____up in equipment or glassware and cause accidents
  - Avoid long, loose _____styles for the same reason.
  - When Bunsen burners are in use, _____sometimes catches on fire
- It is not safe to wear _____footwear, so avoid _____and _____ on lab days.

Using Dangerous Materials

- Use only _____thermometers – these are red/green and not metallic.
- Never taste or put anything in your _____in the science lab.
- Notify a teacher immediately in the case of a _____spill.

Broken Glass

- Tell the teacher!
- _____it up right away - Don't track in it all period
- Place the broken glass in a "_____ _____– never in the regular trash can.

Never Eat or Drink in the Science Lab!

- A good practice is to assume everything in the lab is _____.
- DO NOT _____from lab equipment.
  - NOT EVEN distilled _____.
  - You do not know what another person might have added to the "distilled water" jug.

Outdoor Labs

- Follow all teacher instructions including
- Pay attention to special regarding things that could hurt you.
- Do not things while outside without permission. We need to leave our study areas like we them.

Horseplay

- In a laboratory setting (even outside), horseplay, even if good-natured, is _____.
  - No _____!
  - No _____!

Remember, failure to follow safety rules means .

Science Lab Safety Features – List where they are in our classroom!

1. Fire Extinguisher
2. Fire Blanket
3. Eye Wash Station
4. Fume Hood

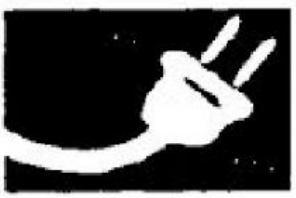

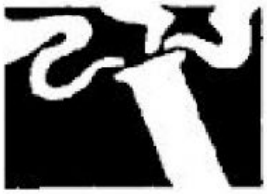

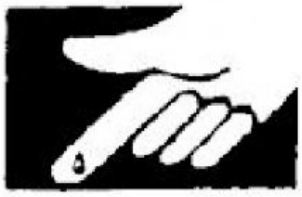

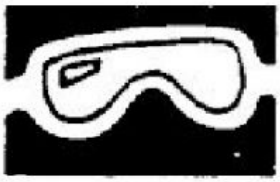

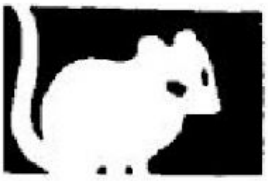

Lab Safety Symbols – What do these mean?

Honors Earth Science
The Scientific Method

Name _____
Period _____ Date _____

Observations

- Scientific thinking usually begins with _____, the process of gathering information about events or processes in a careful, orderly way.
- Observation involves using the senses:

Data

- The information gathered from observations is called _____.
- There are two kinds of data:
  - Quantitative data ~
  - Qualitative data ~
- Which kind of data did you collect about the picture?

Inferences

- Data can be used to make _____.
- An _____ is a logical explanation based on prior knowledge or experience.
- Scientists try to explain events in the _____ by interpreting evidence _____ and _____.

Hypothesis

- After initial observations, the researchers will propose
- A _____ is a proposed scientific explanation for a set of observations.
- Scientists generate hypotheses using _____ and _____.
- Scientific hypotheses must

Scientific Limits

- Good scientists are skeptics, which means that
- Scientists must be open-minded and consider new _____ and _____ if data demand it.

Setting Up A Controlled Experiment

- Testing a hypothesis involves designing an _____.
- The factors in an experiment that can change are called _____.
- Examples of variables include:

Controlled Experiments

- Whenever possible, a hypothesis should be tested by an _____ in which only one variable is _____.
- All other variables should be kept unchanged, or _____.
- This type of experiment is called a _____.

Variables

- The variable that is deliberately changed is called the _____.
- The variable that is observed and that changes in response to the manipulated variable is called the _____.

Recording and Analyzing Data

- Scientists usually keep _____ of their observations or data.
- Sometimes, drawings record certain kinds of observations more _____.
- Numerical data is usually recorded into a _____, and analyzed using _____.

Drawing a Conclusion

- Scientists use the data from an experiment to _____ a hypothesis and draw a _____.
- They use evidence to determine whether the hypothesis was _____ or _____.

The Scientific Method

-
-
-
-
-
-

Reliability

- A key assumption in science is that experimental results can be _____ because nature behaves in a consistent manner.
- When one particular variable is manipulated in a given set of variables, the result should _____ be the same.
- In keeping with this assumption, scientists expect to

Squidward's Symphony

Squidward loves playing his clarinet & believes it attracts more jellyfish than any other instrument he has played. In order to test his hypothesis, Squidward played a song on his clarinet for a total of 5 minutes and counted the # of jellyfish he saw in his front yard. He played the song a total of 3 times on his clarinet and repeated the experiment using a flute and a guitar. He also recorded the number of jellyfish he observed when he was not playing an instrument. The results are shown in the chart.

Trial	No Music	Clarinet	Flute	Guitar
1	5	15	5	12
2	3	10	8	18
3	2	12	9	7

- What is the independent variable?
- What is the dependent variable?
- What should Squidward's conclusion be?
- Are the results reliable?

Honors Biology
Measuring and Graphing

Name _____
Period _____ Date _____

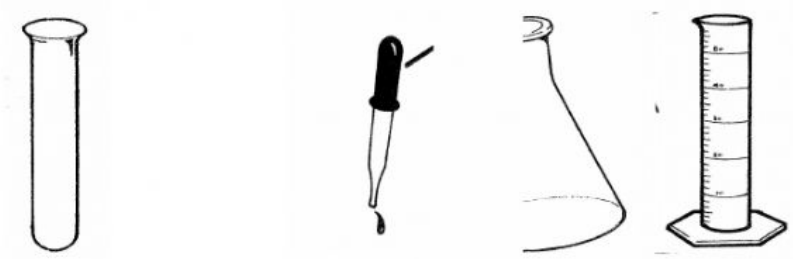

A Scientist's Equipment

Measuring

Mass

Measuring Distance

Measuring Volume

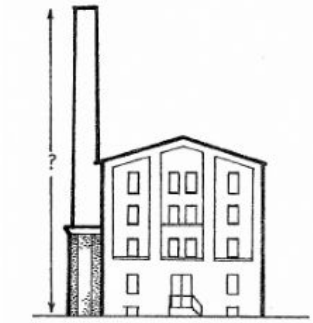

Graphs

- There are 3 kinds of scientific graphs:
  - Bar Graphs
    -
  - Line Graphs
    -
  - Pie Carts (Circle Graphs)
    -

Bar Graphs

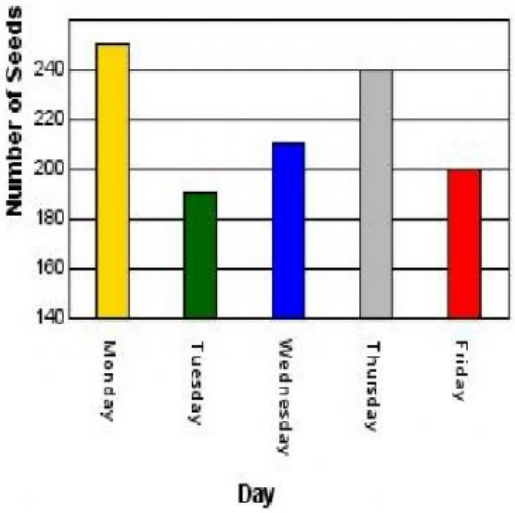

- What is the average number of seeds planted?
- What is the range of the data?
- Three-fourths of the seeds planted on Thursday were watermelon seeds. How many of the seeds planted on Thursday were not watermelon seeds?

Line Graphs

- On which month(s) was there at least 12 inches of rain?
- Between which two months was there the greatest decrease in rain?
- What is the difference in inches of rain between the month with the most rainfall and the month with the least rainfall?

Pie Charts

- List the seasons in order from the season with the fewest votes to the season with the most votes.
- What is the most popular season?

A Fall 37%

B Summer 21%

C Spring 23%

D Winter 19%