This file was downloaded from the American Curriculum website

American curriculum almanahj.com/us

MATH IN TEST FINAL الملف

Almanahj Website → American curriculum → 1st Grade → Science → Term 1 → The file

More files for 1st Grade , Subject Science , Term 1

Worksheet about Absorption	1
Worksheet about insects	2
Worksheet about push and pulley	3
Worksheet about First Scince Exam	4
Worksheet about Human body parts	5
Review for final test	6
Science Exam	7

Viet Anh Primary School Name..... Nickname..... Class: 2A3	1st SEMESTER TEST School year: 2020-2021 Grade: 2 Subject: Maths Time: 35 minutes	Supervisor 1 Supervisor 2
Marks	Comment	

DOWNLOAD MORE FROM alManahj.com/us

1. What is the equivalent of 39 + 2?

a. 28 + 14 b. 50 - 9 c. 12 + 32 d. 42 – 8

2. What is 27 rounded to the nearest 10?

a. 15 b. 10 c. 20 d. 30

3. What is 75 rounded to the nearest 10?

a. 80 b. 90 c. 100 d. 86

4. A tricycle has 3 wheels. How many wheels are there on 4 tricycles?

A. 7 B. 6 C. 12 D. 34

5. What is the equivalent of 46 – 6?

A. 23 + 4 B. 22 + 9 C. 35 + 5 D. 13 + 6

6.

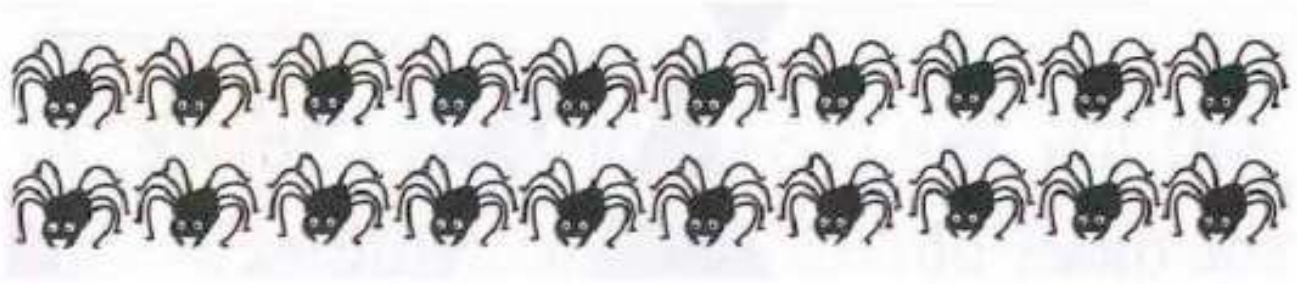

Choose the correct answer:

A. 10 x 3 B. 5 x 2 C. 10 + 10 D. 3 x 5

7.

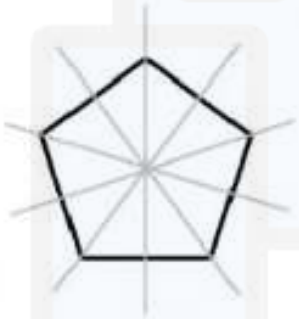

How many lines of symmestry?

DOWNLOAD MORE
FROM
alManahj.com/us

A. 4 B. 6 C. 10 D. 5

8.

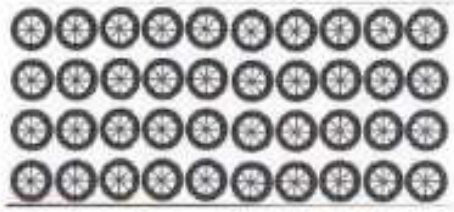

Choose the correct answer:

A. 4 x 3 B. 10 x 4 C. 4 + 10 D. 10 x 10

9. Find the equal of: **15 + 7 =**

A. 10 + 5 B. 5 + 20 C. 12 + 10 D. 20 – 10

10.

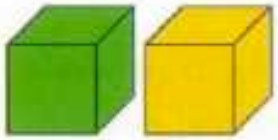

How many faces can you see?

A. 3 faces B. 12 faces

C. 6 faces D. 2 faces

11.

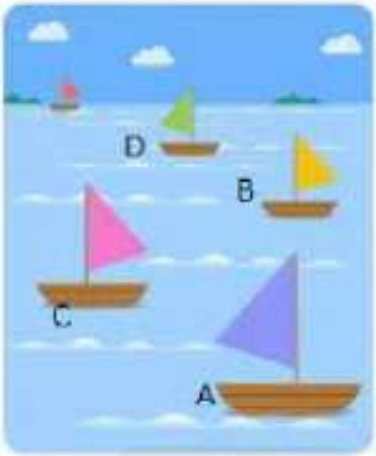

Which boat is the furthest? Circle the correct answer:

A. B. C. D.

DOWNLOAD MORE FROM alManahj.com/ae

12.

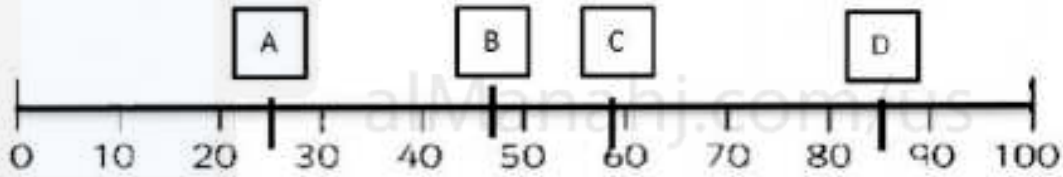

Where is number 25?

a. A b. B c. C d. D

13.

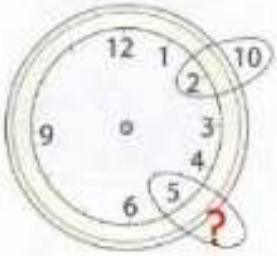

What number is on the question mark '?' ?

A. 9 B. 3

C. 7 D. 10

14.

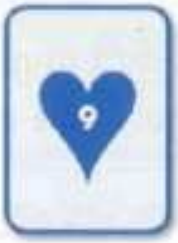

The ♡ card is number pairs to 20. What number is on the other side of ♡

card? A. 21 B. 11 C. 20 D. 13

15.

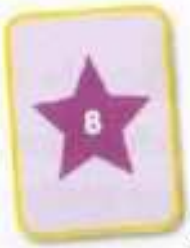

The ☆ card is number pairs to 30. What number is on the other side of ☆ card?

A. 20 B. 22 C. 28 D. 30

16.

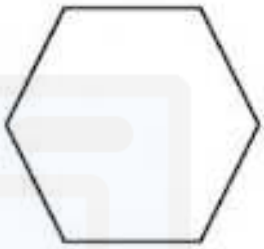

What shape is it?

A. Pentagon B. Triangle C. Circle D. Hexagon

DOWNLOAD MORE FROM alManahj.com/us

17.

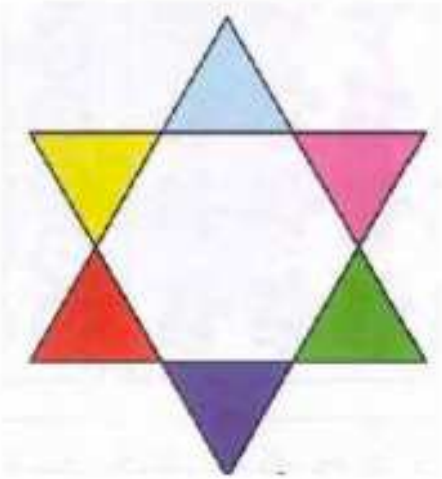

How many triangles do we use to make this star?

A. 6 B. 4 C. 8 D.10

18.

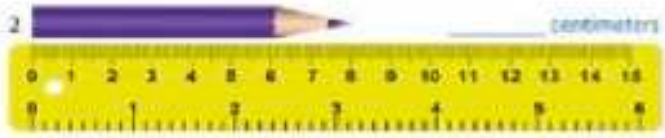

How long is the pencil?

7 centimeters

8 centimeters

9 centimeters

19. There are 46 students in a class. 24 of them are girls. How many boys are there in the class?

A. 22 B. 70 C. 48

20.

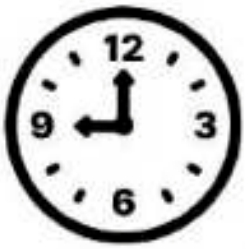

What time is it?

A. twelve o'clock

B. nine o'clock

C. three o'clock

DOWNLOAD MORE FROM
alManahj.com/us

21. There are 28 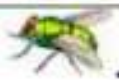 .
14 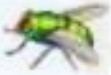 fly away.
How many are left? _____

A. 12 B. 15 C. 14

22. You have number 42. Should you round up or round down?

A. Round up B. round down

23. Find the midpoint number in the list:

0 10 20 30 40 50 60 70 80 90 100

A. 30 B. 50 C. 60

24. What number is this? 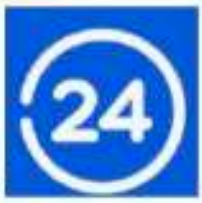

A. twenty-five B. twenty-four C. thirty-four

25.

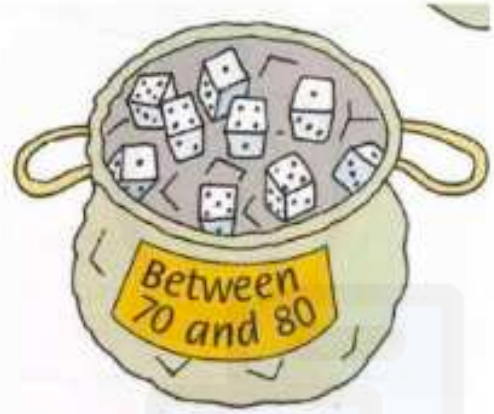

Find the numbers between 70 and 80:

70,71,72,73,74,75,76,77,78,79

71,72,73,74,75,76,77,78,79

DOWNLOAD MORE FROM alManahj.com/us

26.

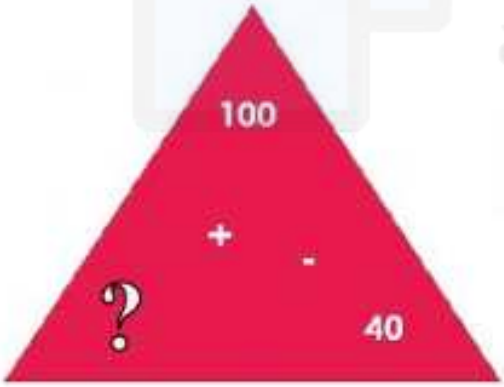

Find the fact family for number pairs to 100:

50

60

40

27.

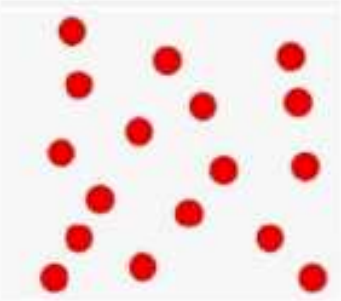

How many dots are there?

A. seven

B. seventy

C. seventeen

28.

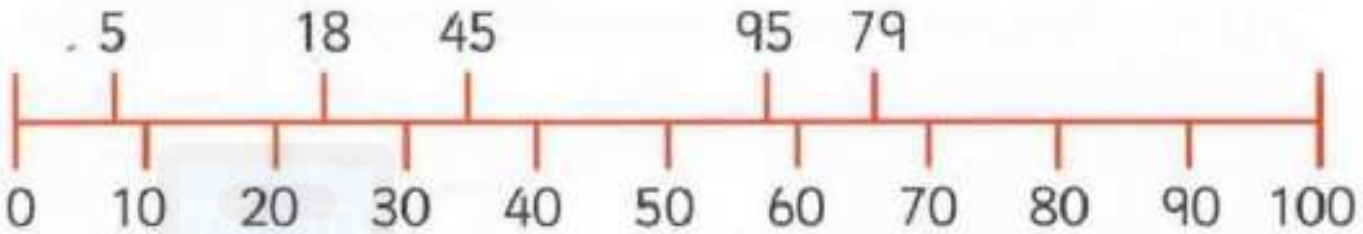

Choose True (T) or False (F)

T F

DOWNLOAD MORE FROM Manahi.com/us

29. Jessy keeps a football in the air within 1 minute.

John keeps a football in the air within 30 seconds

Who keeps a football in the air longer?

A. Jessy B. John C. both

30.

If Lucy is paid $1 for every wheel she cleans, how many dollars does she get to clean five tricycles?

A. 10 B. 20 C. 15