This file has been downloaded from the Almanahj website

American curriculum
almanahj.com/us

The file: Worksheet about Multiplication and length

Almanahj Website ⇒ American curriculum ⇒ 2nd Grade ⇒ Math ⇒ Term 1

More files for: 2nd Grade subject Math - Term 1

Worksheet about math review	1
Worksheet about Cumulative practice in math	2
Worksheet about Multiplication	3

Social Media links for 2nd Grade

Bismillahirrahmanirrahiim

Answer the questions below.

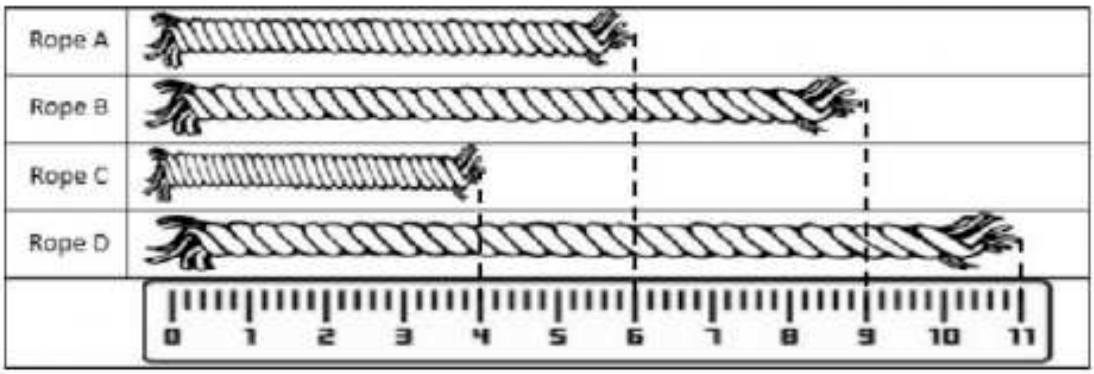

Look at the picture below to answer number 1 and 2.

1. a) The length of the rope A is _____ cm.

   b) The length of the rope B is _____ cm.

   c) The length of the rope C is _____ cm.

   d) The length of the rope D is _____ cm.

2. a) The longest item is the rope _____.

   b) The shortest item is the rope _____.

   c) The rope A is _____ cm shorter than rope D.

   d) The rope B is _____ cm longer than rope C.

3. Complete the sentences with the correct word based on the pictures.

   a)

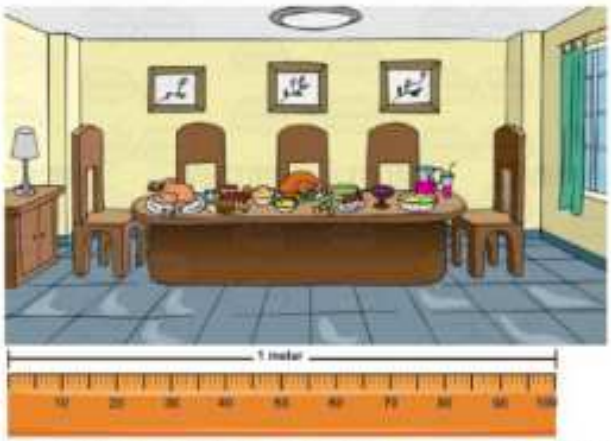

   The length of a dining room is _____ than 1 metre.

   b)

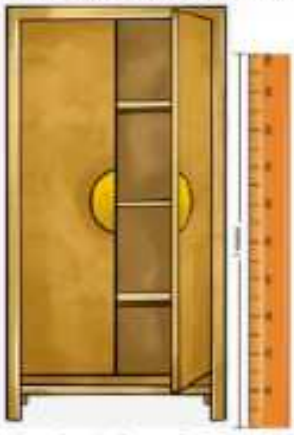

   The height of a cupboard is _____ than 1 metre.

DOWNLOAD MORE FROM almanahi.com/us

c)

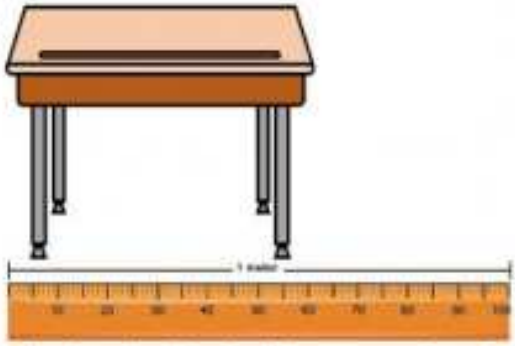

The length of a desk is _____ than 1 metre.

4. What are the missing numbers?

a)

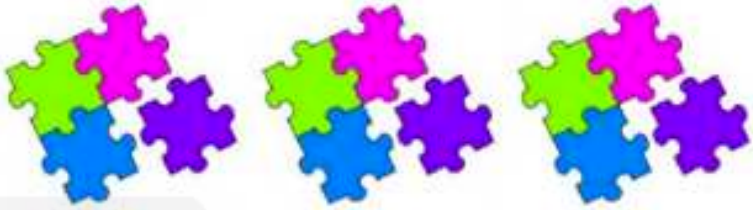

3 groups of ☐

4 + 4 + 4 = ☐

3 x 4 = ☐

b)

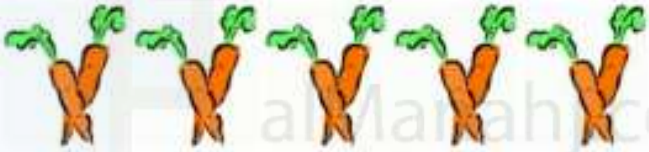

5 groups of ☐

2 + 2 + 2 + 2 + 2 = ☐

5 x 2 = ☐

DOWNLOAD MORE FROM almanahj.com/us

5. Complete the missing numbers.

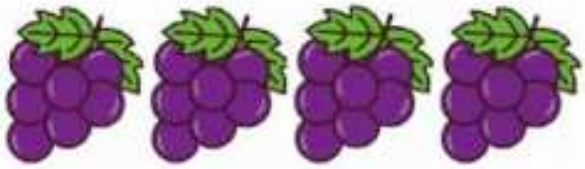

4 groups of 7

☐ + ☐ + ☐ + ☐ = ☐

☐ sevens = ☐

6. Write the multiplication sentences.

a)

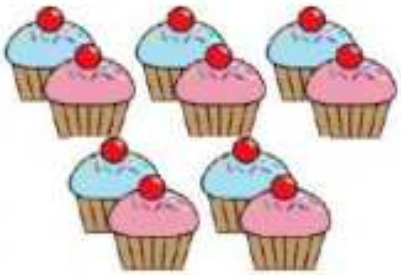

☐ ◯ ☐ = ☐

b)

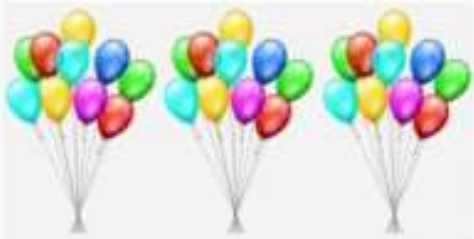

☐ ◯ ☐ = ☐

7. Complete.

a. 5 x 10 = ☐

b. 7 x 2 = ☐

c. 5 x 9 = ☐

d. 10 x 6 = ☐

8. Type the missing numbers.

a) Alya recites A Qur'an 2 times in a day.

How many times does Alya recite Al Quran in five days?

☐ X ☐ = ☐

She recites Al Qur'an ☐ times in 5 days.

DOWNLOAD MORE
ahlinahj.com/us

b)

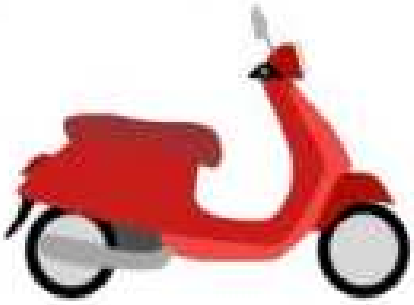

There are 10 motorbikes in parking lot. Each motorbike has 2 wheels.

How many motorbike wheels in parking lot altogether?

☐ X ☐ = ☐

There are ☐ wheels altogether.