This file was downloaded from the American Curriculum website

American curriculum almanahj.com/us

subtraction and Addition about Worksheet الملف

Almanahj Website → American curriculum → 5th Grade → Math → Term 1 → The file

More files for 5th Grade , Subject Math , Term 1

Worksheet about finding mass	1
Worksheet about addition subtraction decimals	2
Worksheet about Numbers	3
Worksheet about Integer review	4
Worksheet about Addition and subtraction	5

Math Quiz

Top row to show carrying over and borrowing (can have more than one thing in each square
Middle rows for questions
Bottom row for answers
Only 1 thing in each square (number, or symbol)

1)

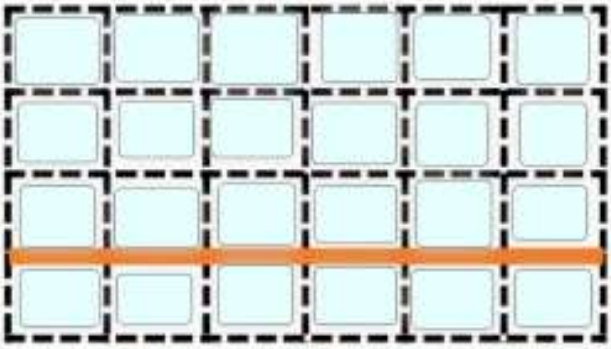

6.452 - 4.804

2)

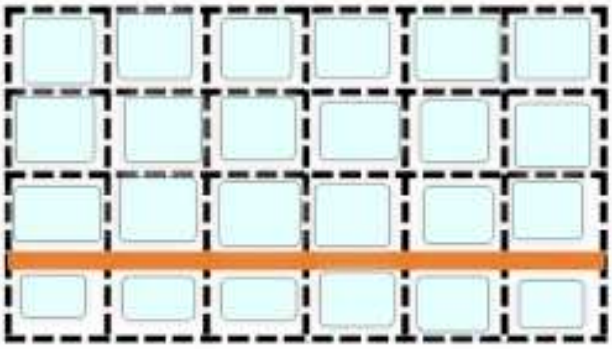

26.53 - 8.364

3)

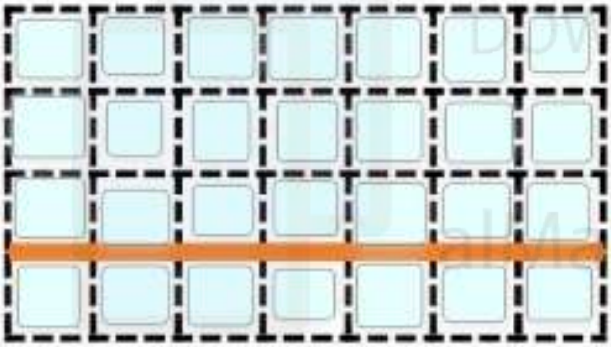

62.042 + 49.17

4)

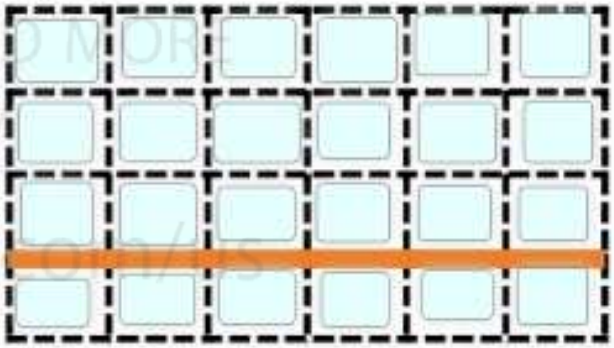

873.8 - 91.02

DOWNLOAD MORE FROM almanahj.com/ae

5)

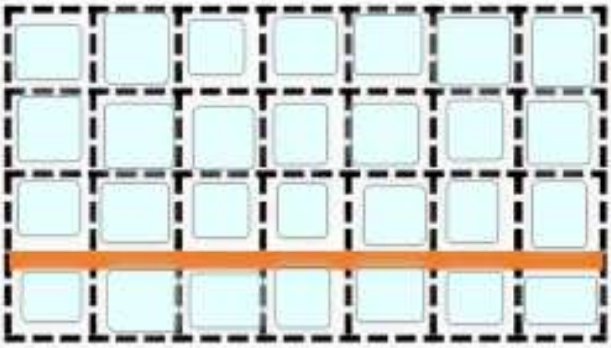

75.75 + 62.087

6)

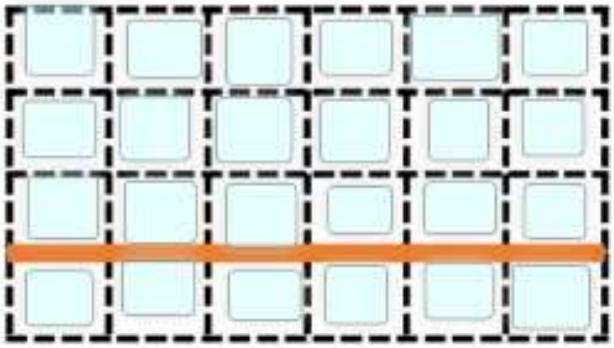

34.03 - 3.241

7)

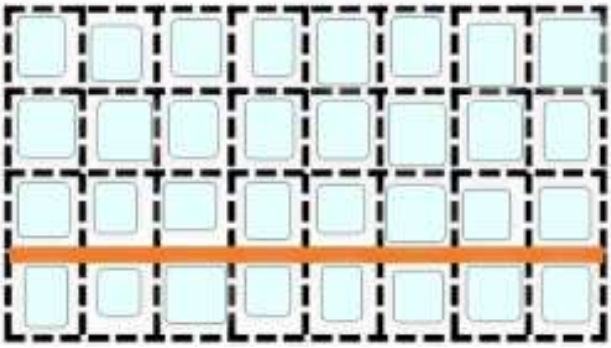

3 584.7 + 760.308

8)

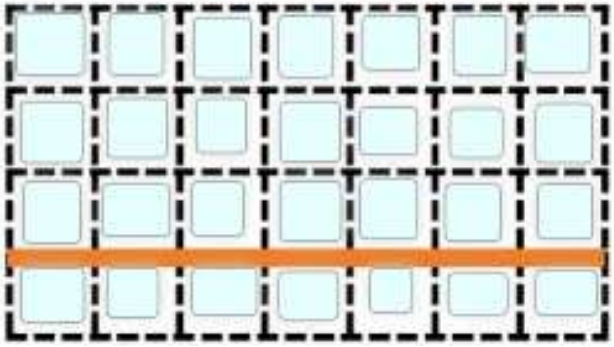

38.06 + 25.163

Choose the correct symbol for each

-3		+2
-8		-11
0		-15
-16		+12
-36		-34
+818		-823

DOWNLOAD MORE
FROM
alManahj.com/us

Put the following integers in order from least to greatest

a) 0, -26, +34, -14, +25

Put the following integers in order from greatest to least

b) -45, +53, -44, -24, +23

Put the following integers in order from greatest to least

c) +278, -360, -276, +254, -355

For each situation, would you use a positive or negative integer?

a) You use a credit card to go shopping		b) A plane is 35 000km in the air	
c) A car uses 23L of gas		d) The temperature drops in November	
e) You read 13 pages during reading time		f) The number of elks in Yellowstone after wolves are brought back	

Grade 7's Only

DOWNLOAD MORE FROM aimanany.com/us

For each question, rewrite the question before answering.
Don't use spaces between numbers and symbols

Example: +1 +(+7) = +1+7= +8

1) +5 +(+12) =

2) -11 –(-20) =

3) +28 -(+6) =

4) +33 +(-21) =

5) +65 -(-7) =

6) -5 –(+15) =

7)

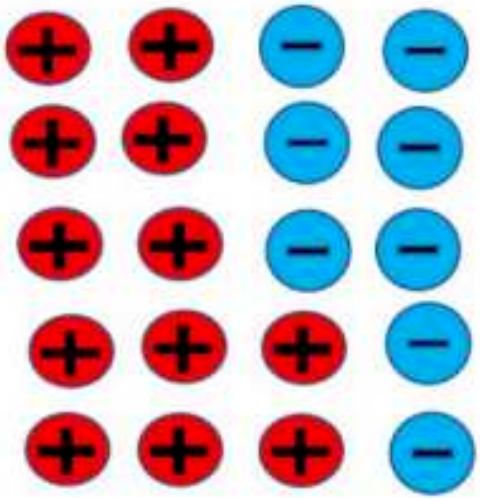

Click and drag the counters to the grid to show how you would solve +4-(-4) =
Use the box to explain what you did. Make sure to explain how you used zero pairs. You do not need to use all the counters and spaces in the table.
